Addition Worksheet

Complete the problems:

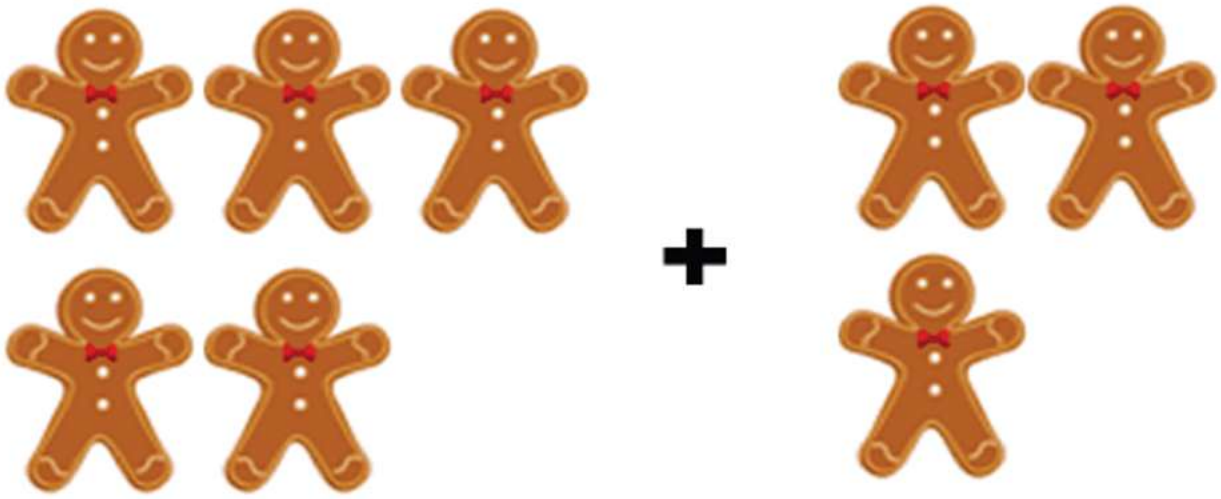

+ = _____

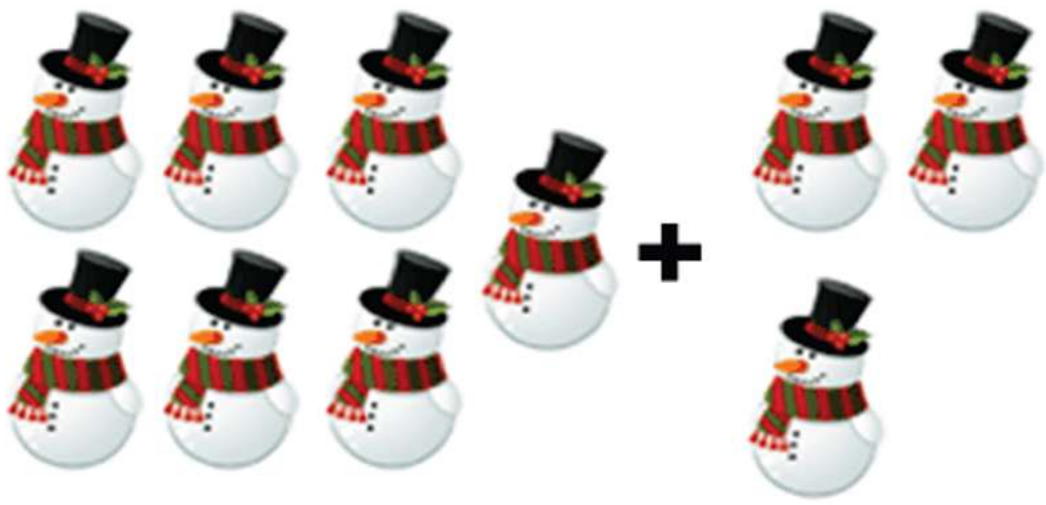

+ = _____

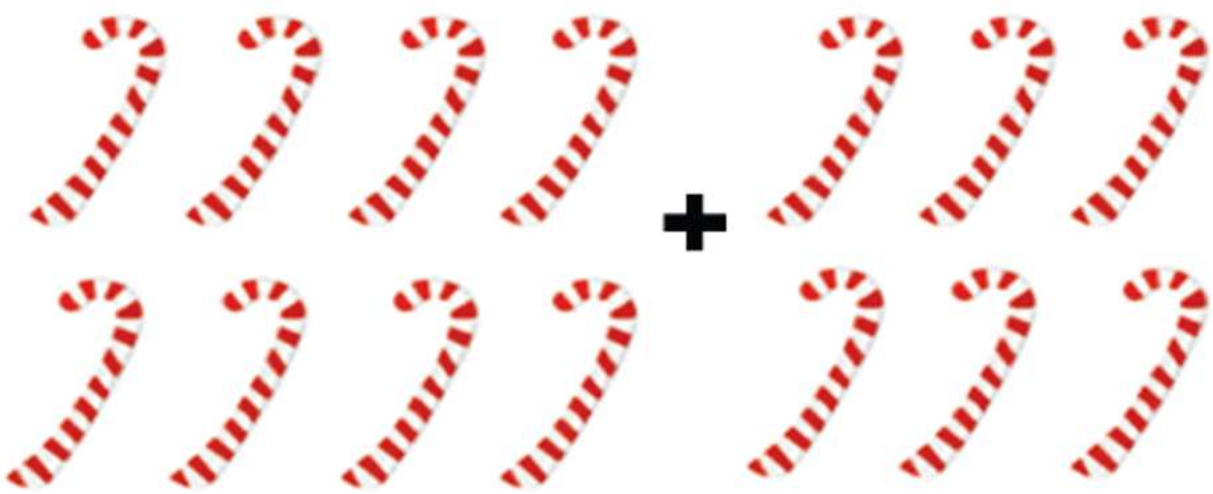

+ = _____

Provided for EducationWorld.com, created by FreePrintableOnline.com. Users may reproduce this worksheet for educational purposes only.