One Less

Directions: Count the objects in each set. Draw a set with **one less** in the box on the right.

1. 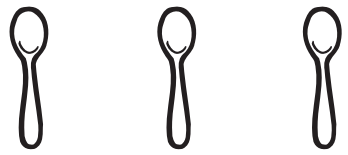	
2. 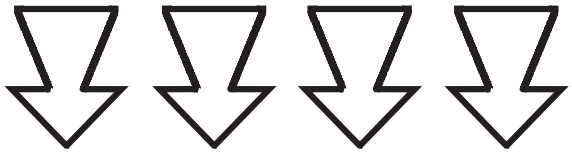	
3. 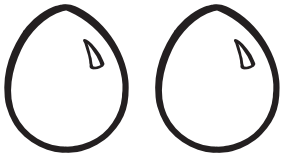	
4. 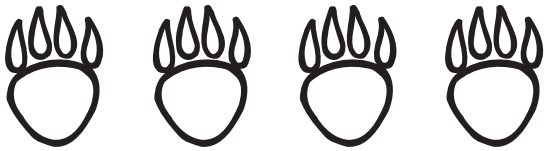	
5. 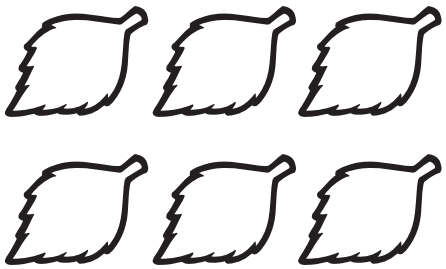	

 ©Teacher Created Resources, Inc.