Looking at the Clock

Write the time shown on each clock.

1.

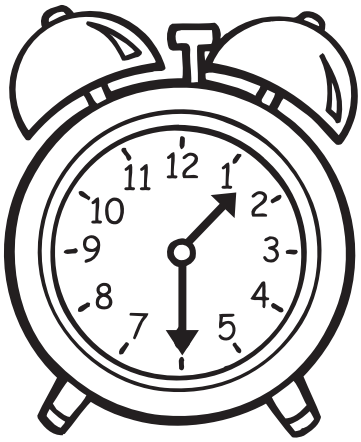

:

2.

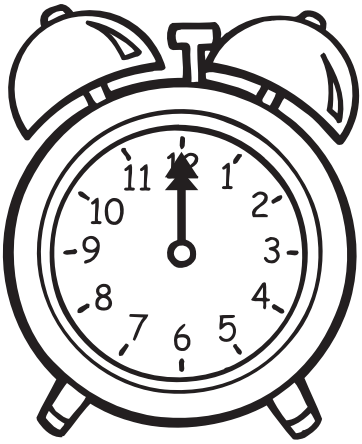

:

3.

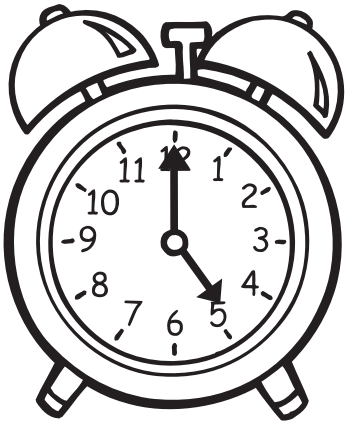

:

4.

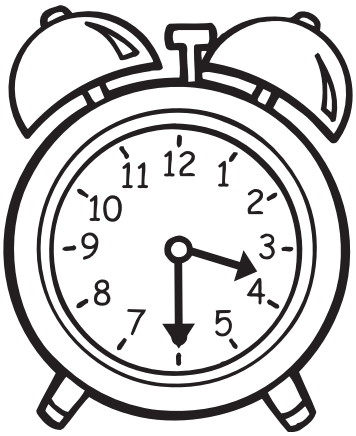

:

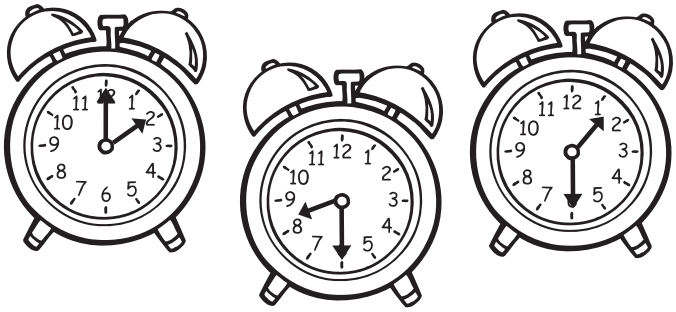

Look at the three clocks below.
Circle the clock that is closest to the time you go to bed.

 ©Teacher Created Resources, Inc.