Dandy Division Squares

Directions: Divide going across and down. Write the missing numbers. Study the example.

Example

48	8	6
12	4	3
4	2	2

Square #1

64		4
	4	
8		2

Square #2

120		3
	20	
2		1

Square #3

200		4
	10	
5		1