DAILY Warm-Up 45

Name _____ Date _____

1.

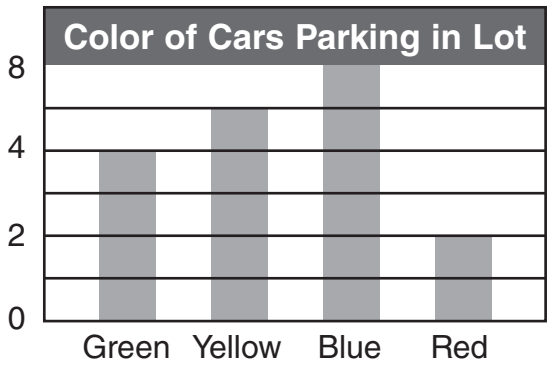

Use the bar graph to answer the questions. (*Circle the correct letter.*)

Of which color car were there the **most**?

A. green **B.** blue **C.** red

Of which color car were there the **least**?

A. yellow **B.** green **C.** red

2.

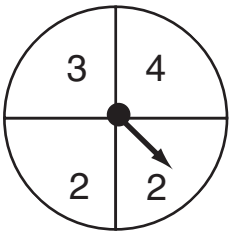

Which is **true** about the spinner? (*Circle the correct letter.*)

A. It is most likely you will land on a 2.

B. It is most likely you will land on a 3.

DAILY Warm-Up 46

Name _____ Date _____

1.

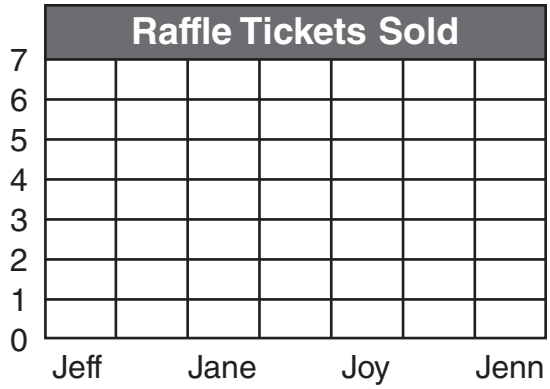

Complete the graph using the information below. Shade one square with your pencil for each mark.

Raffle Tickets Sold	
Jenn	卌
Jeff	卌 |
Joy	卌 ||
Jane	||||

2.

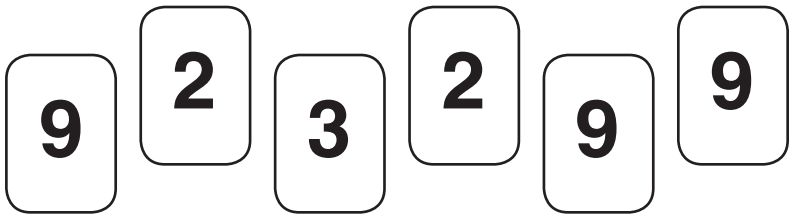

If you grab one card without looking, which card will you **most likely** pick? (*Circle the correct letter.*)

A. Number 3

B. Number 2

C. Number 9

 ©Teacher Created Resources, Inc.