Count the Candles

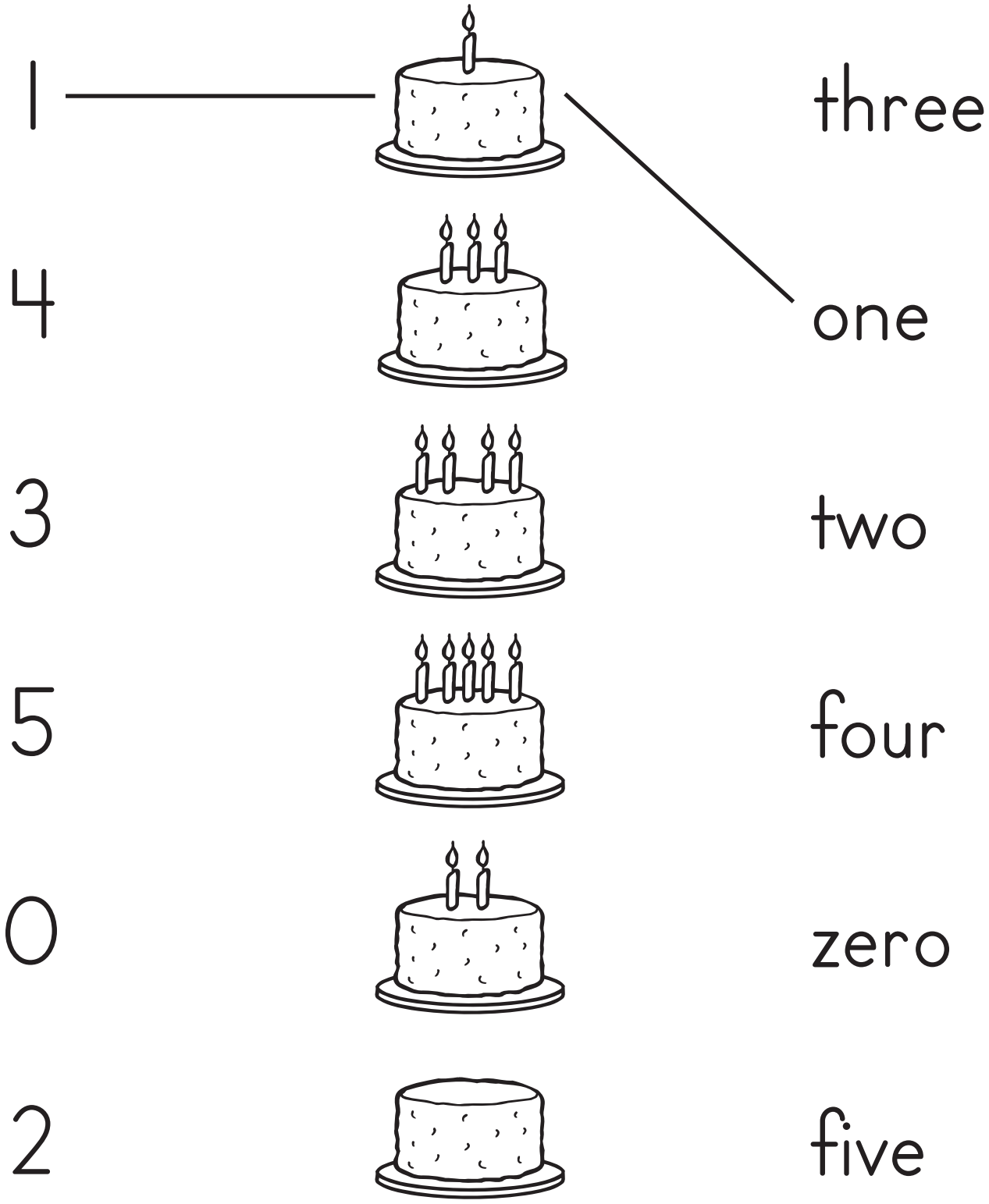

Directions: Count the number of candles on each birthday cake. Match the number of candles to the number and the word by drawing a line to each.