Name _____

Vertical Addition

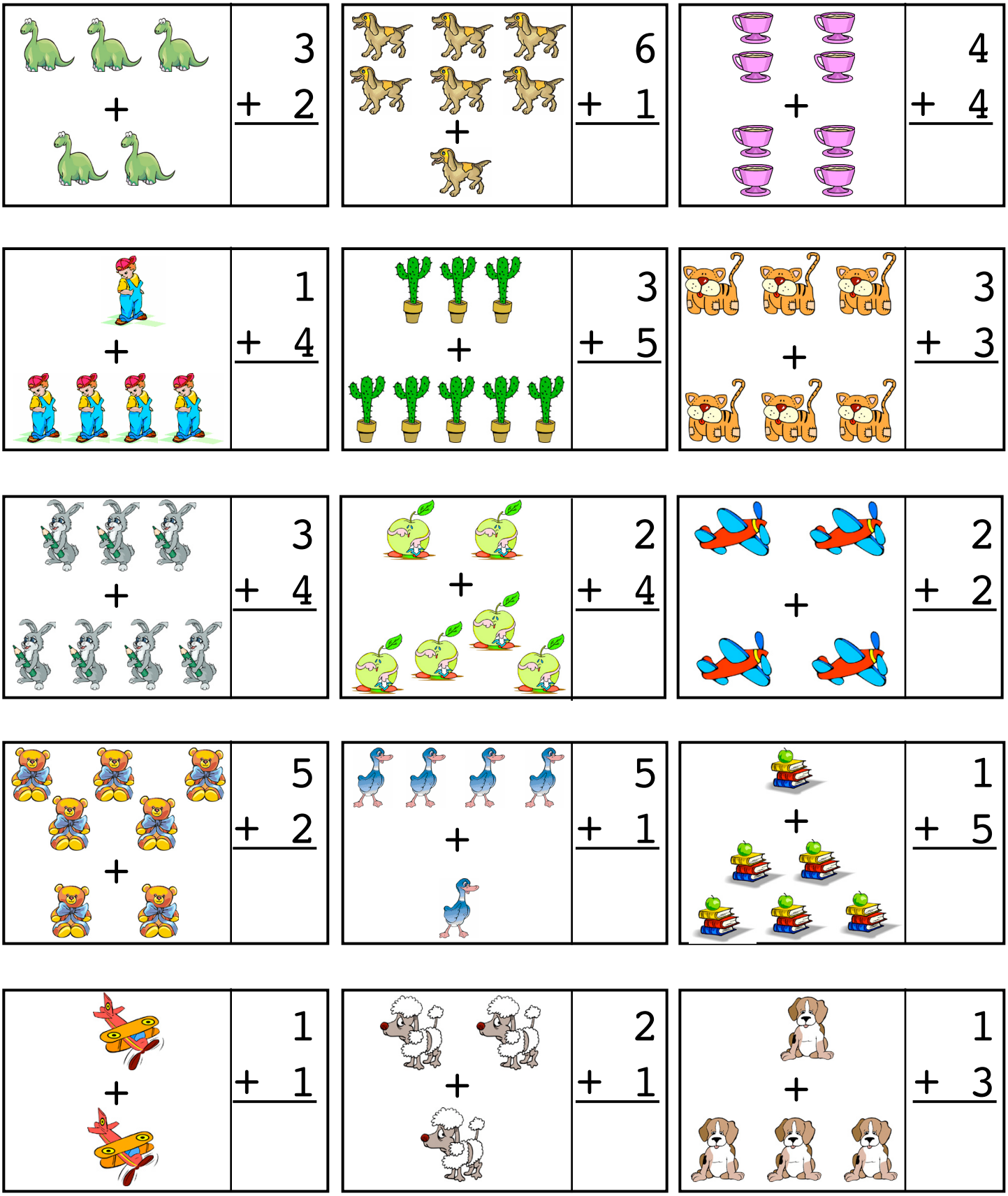

Count the images in each box. Print the answer under the line.

+	3 + 2
+	6 + 1
+	4 + 4
+	1 + 4
+	3 + 5
+	3 + 3
+	3 + 4
+	2 + 4
+	2 + 2
+	5 + 2
+	5 + 1
+	1 + 5
+	1 + 1
+	2 + 1
+	1 + 3

Copyright@ 2009 Comp Ed, Inc.