Trace each numeral, then circle the number of stars.

1 2 3

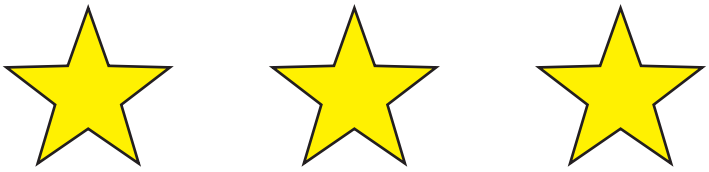

Circle each set with the <u>same</u> number of objects.

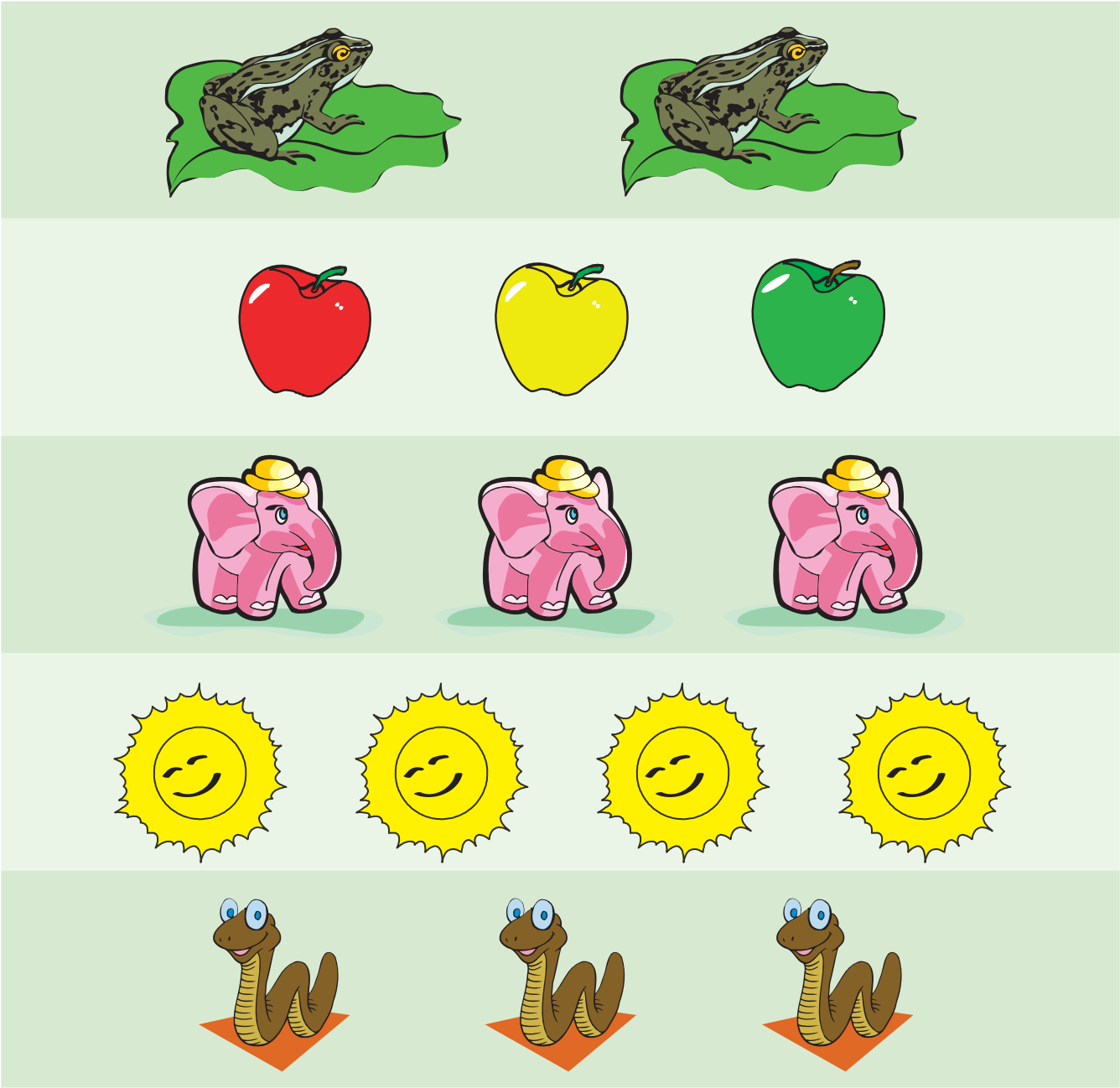

Trace each numeral, then circle the number of stars.

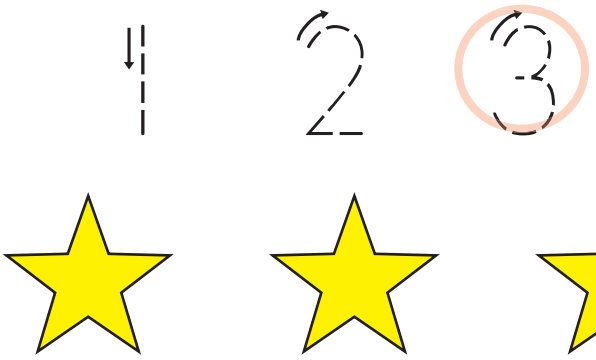

Circle each set with the <u>same</u> number of objects.

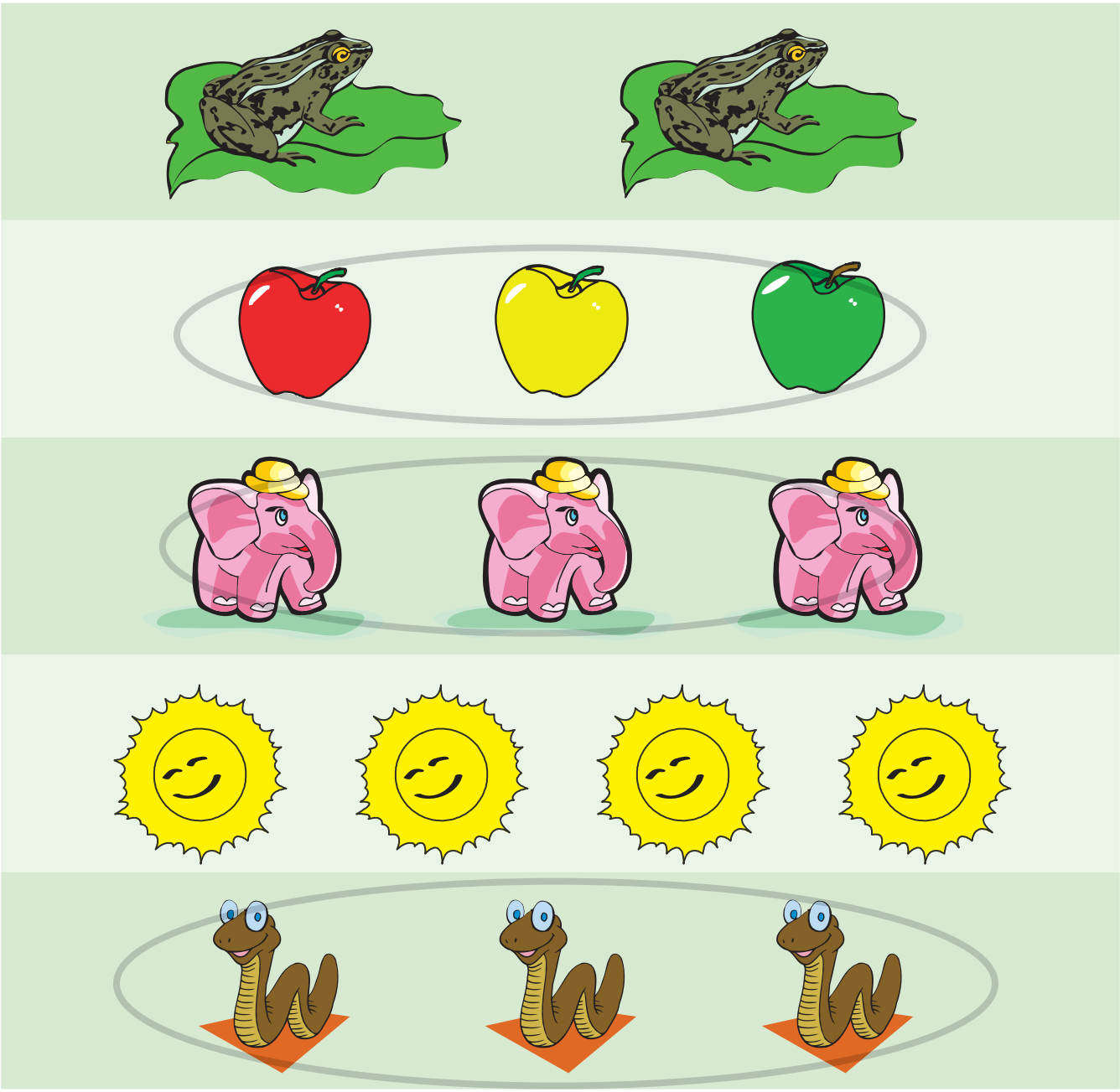