Name _____

Horizontal Addition

Read the problem. Write the answer on the line.

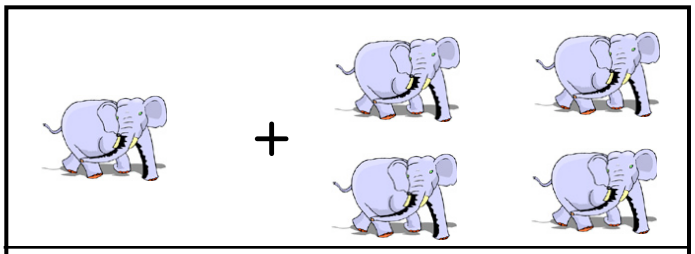

1 + 4 = _____

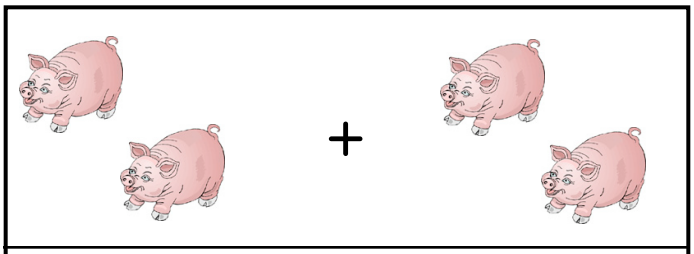

2 + 2 = _____

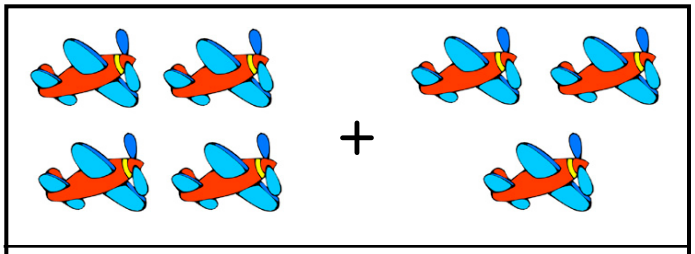

4 + 3 = _____

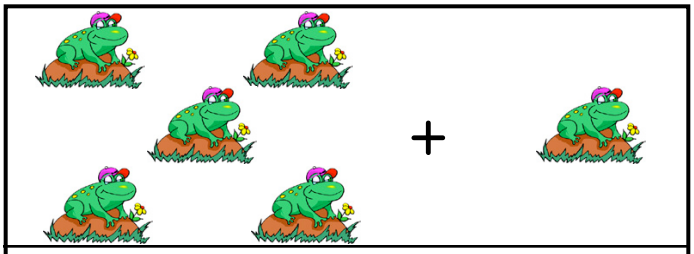

5 + 1 = _____

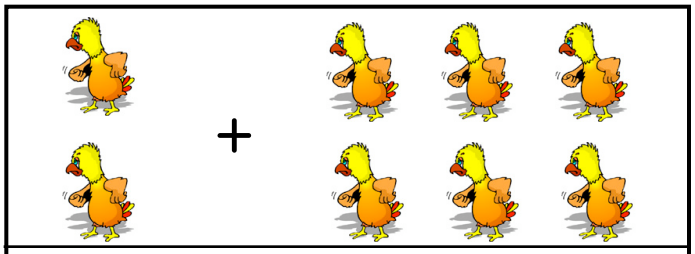

2 + 6 = _____

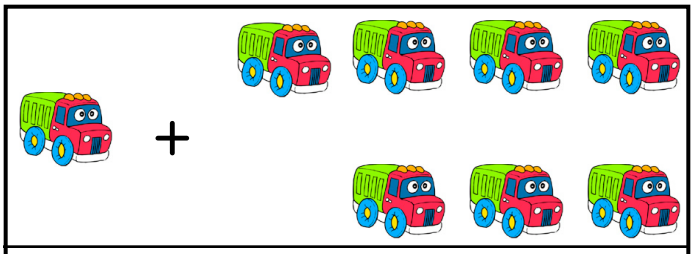

1 + 7 = _____

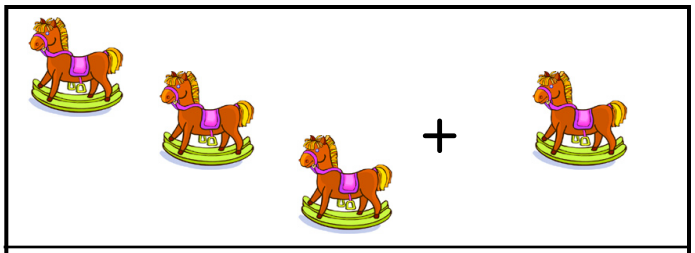

3 + 1 = _____

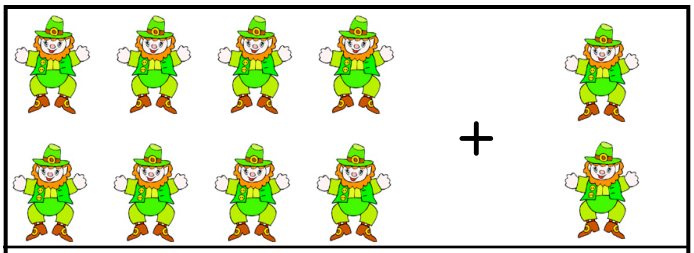

8 + 2 = _____

Copyright@ 2010 Comp Ed, Inc.